Naam:

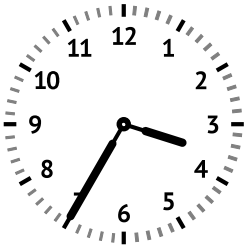

5 over half 4

.....

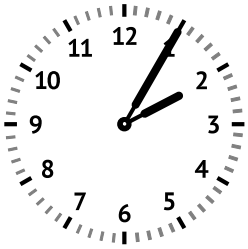

.....

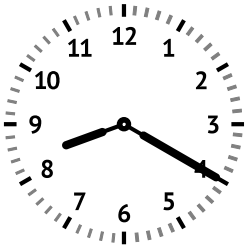

.....

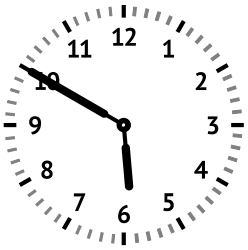

.....

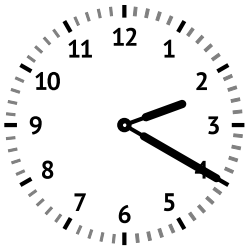

.....

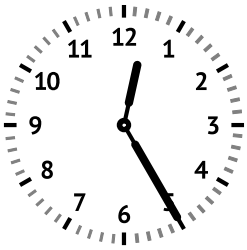

.....

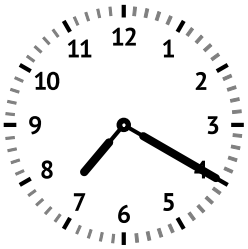

.....

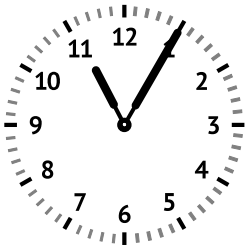

.....

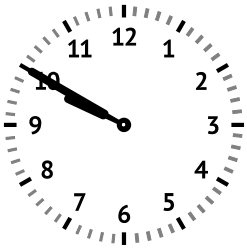

.....

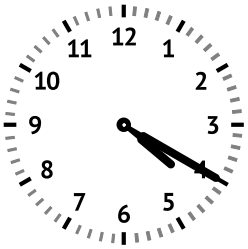

.....

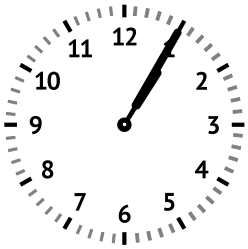

.....

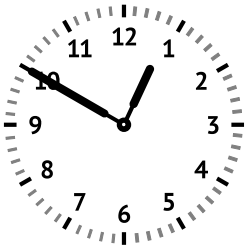

.....

klokrekenen.nl